Which representation would help you solve?

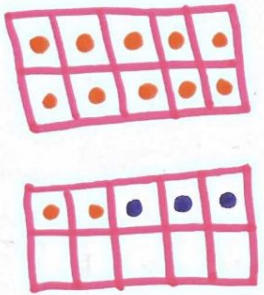

Ten frames

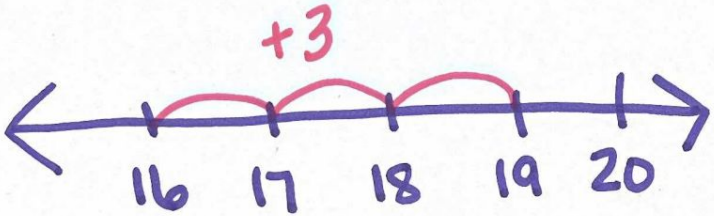

Number Line

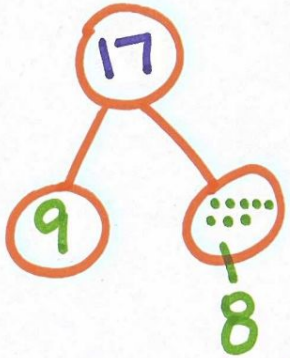

Number bond

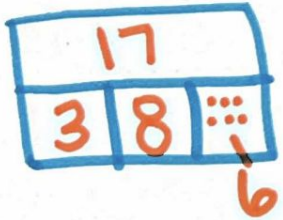

Part, Part, Part Whole Mat

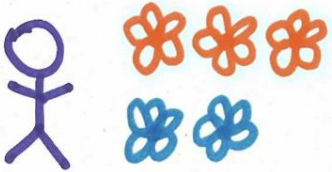

Quick Sketch

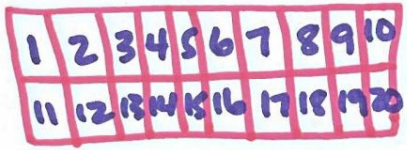

1-20 Chart

Source: Dani Fry, via Edutopia